Chapter 22: Amine Synthesis Worksheet

NOMENCLATURE

Do problems 1 and 2 in Morrison and Boyd.

SYNTHESIS

Outline a possible laboratory synthesis of each of the following starting with benzene, toluene, and any alcohols of your choice.

1.

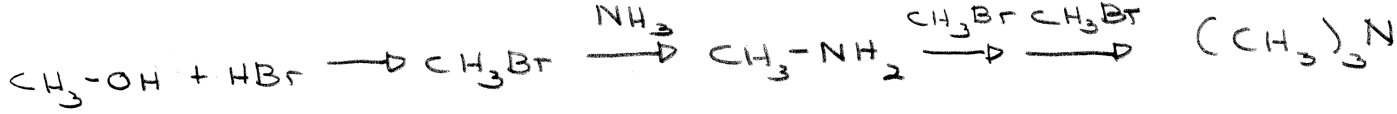

trimethylamine

2.

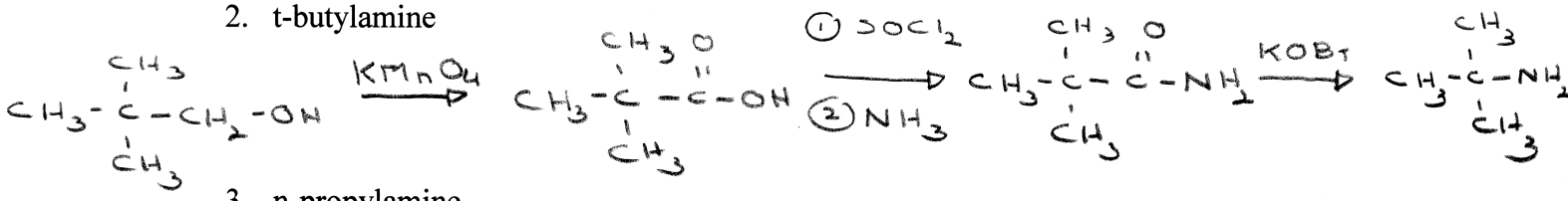

t-butylamine

3.

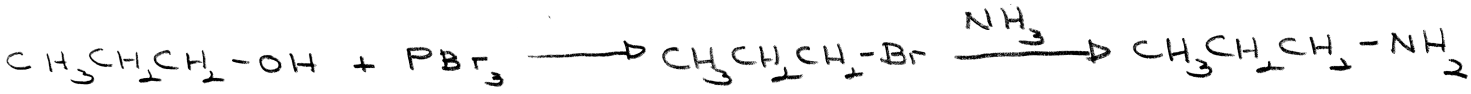

n-propylamine

4.

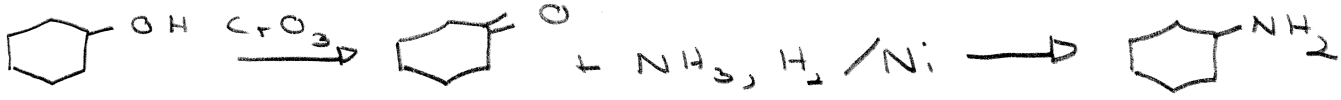

cyclohexylamine

5.

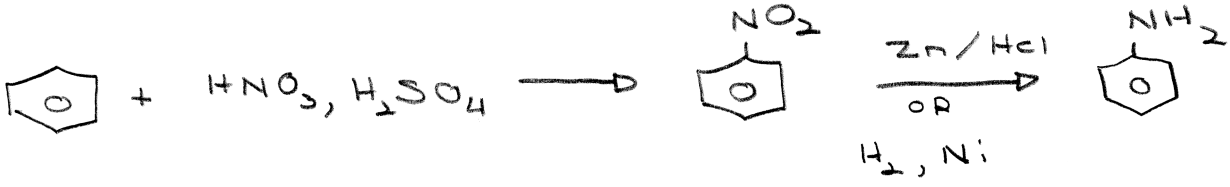

aniline